NAME: _____

Balancing

http://illuminations.nctm.org/imath/across/balance/shapes.html

1.

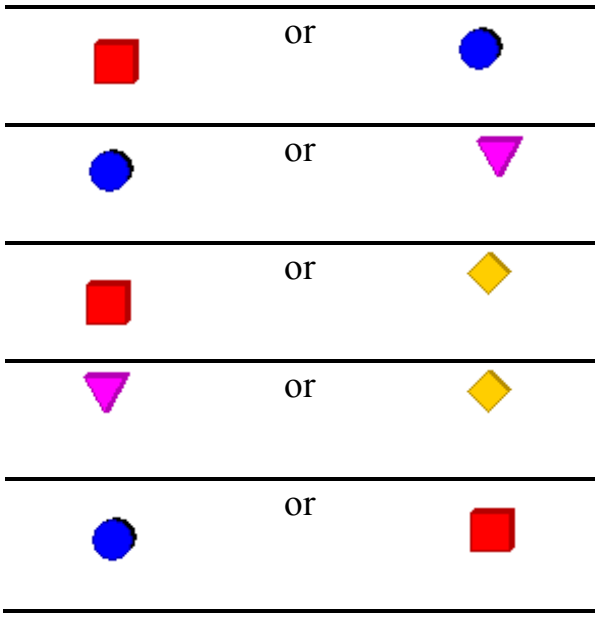

Which is heavier?

2.

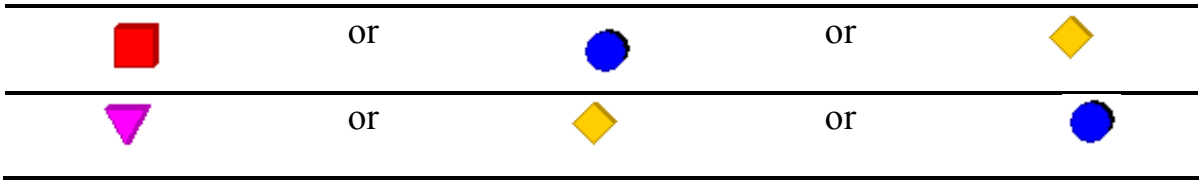

Which is heaviest?

3.

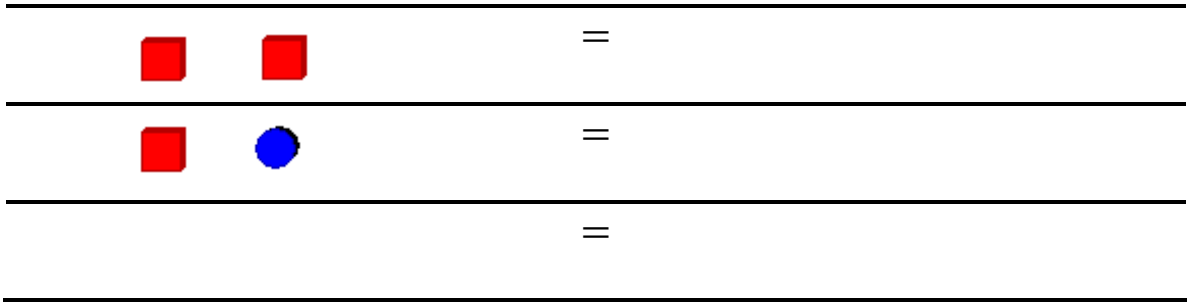

Finish these using the balance.