Additional Practice Problems for Conformational Analysis

(Answers on next page)

1.

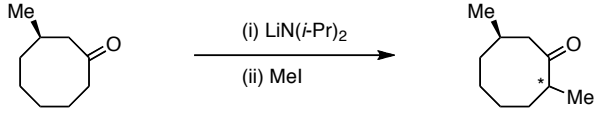

Predict the stereochemistry of the product and explain your reasoning.

2.

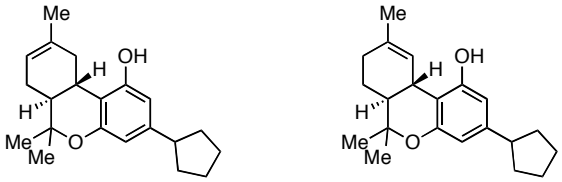

What is the more stable C=C isomer in the two THC structures?

2.

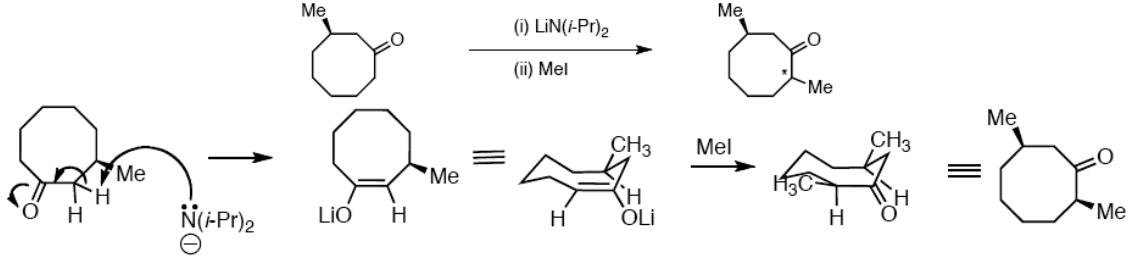

Predict the stereochemistry of the product and explain your reasoning.

Back face is blocked by cyclooctene ring.

5.

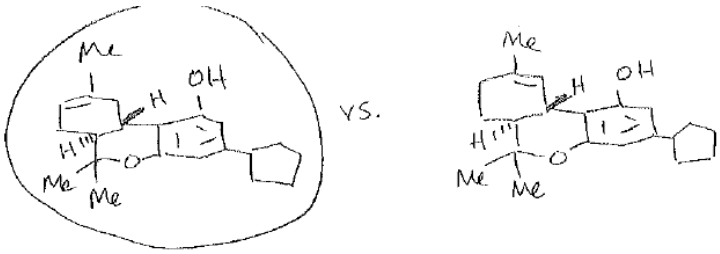

trans → opposing effects @ fusion

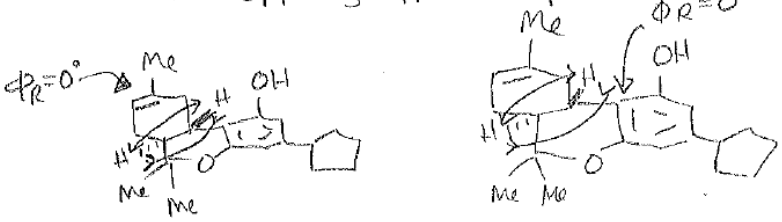

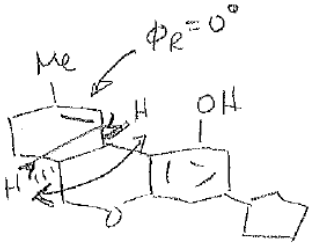

Reinforcing Effects
More stable.

"

Opposing Effects
Less stable.