Name: _____

Chem 633: Advanced Organic Chemistry 2011 ··· Midterm 2

Please answer the following questions *clearly and concisely*. In general, use pictures and less than 10 words in your answers.

Write your answers in the space provided.

Write your initials on each page you want graded.

There are 16 total pages to this exam. The last 2 pages were intentionally left blank and may be used for scratch paper. Please be sure your copy has 16 pages before you begin.

Molecular models are allowed.

Calculators are unnecessary and prohibited.

Problem	Points
1	_____/10
2	_____/18
3	_____/6
4	_____/6
5	_____/10
6	_____/10
TOTAL	**_____/100**

1. (15 points) Please state whether the following groups are homotopic, enantiotopic or diastereotopic. (No explanation is necessary.)

(a)

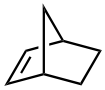

Faces of this olefin:

(b)

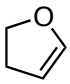

Faces of this olefin:

(c)

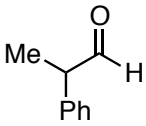

Faces of this aldehyde:

(d)

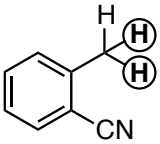

Circled hydrogens:

(e)

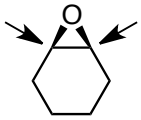

Noted carbons of this epoxide:

2.

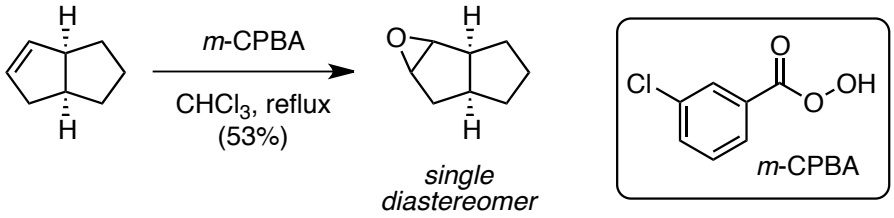

(10 points) (a) Only one diastereomer is formed in the following epoxidation (Shull, B. K.; Sakai, T.; Nichols, J. B.; Koreeda, M. *J. Org. Chem.* **1997**, *62*, 8294). Please predict the stereochemistry of the product and clearly draw the predicted diastereomer.

(b) Using clearly drawn pictures and few words, explain your prediction in part (a).

3.

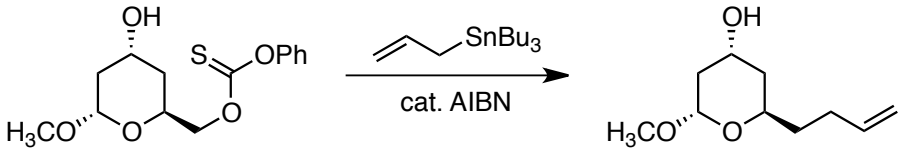

(10 points) Please propose a reasonable arrow-pushing mechanism for the following transformation (Grossman, p. 267).

4.

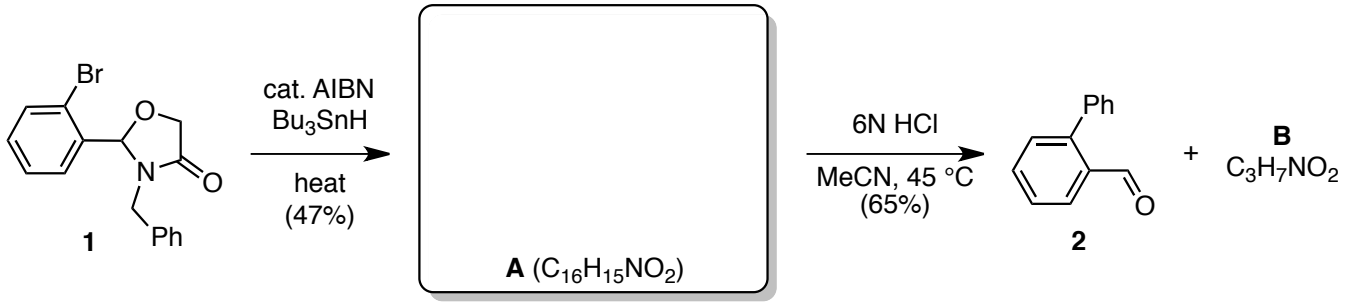

(15 points)5 (a) Please propose a structure for **A** in the following scheme (Giraud, L.; Lacote, E.; Renaud, P. *Helv. Chim. Acta* **1997**, *80*, 2148).

(b) Please propose a reasonable arrow-pushing mechanism for the transformation of **1** to **A**.

(4 – continued)

(c) Please propose a reasonable arrow-pushing mechanism for the transformation of **A** to **2**.

5.

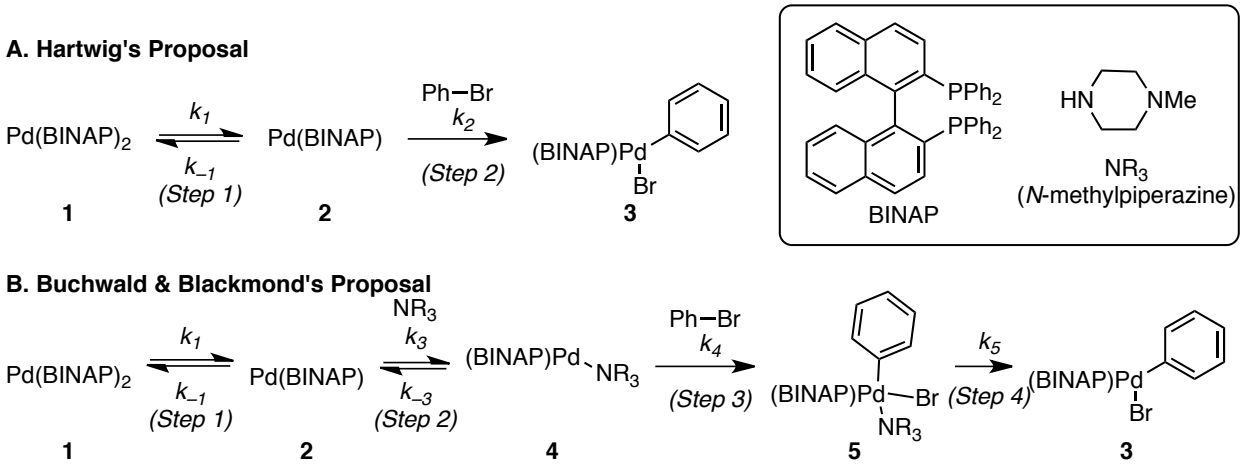

(25 points) In the early 2000's, Hartwig and Buchwald & Blackmond debated whether amine accelerated the rate of oxidative addition of palladium into C–Br bonds. Hartwig proposed mechanism A, in which amine is not involved in the oxidative addition. Buchwald & Blackmond proposed mechanism B, in which amine accelerates the oxidative addition. (Shekhar, S.; Ryberg, P.; Hartwig, J. F. *Org. Lett.* **2006**, *8*, 851)

(a) Please write the predicted rate law for Mechanism A, assuming step 2 is rate-determining and step 1 is rapid and reversible in comparison to step 2.

(b) Please write the predicted rate law for Mechanism B, assuming step 3 is rate-determining and all prior steps are rapid and reversible.

(5 – continued)

(c)

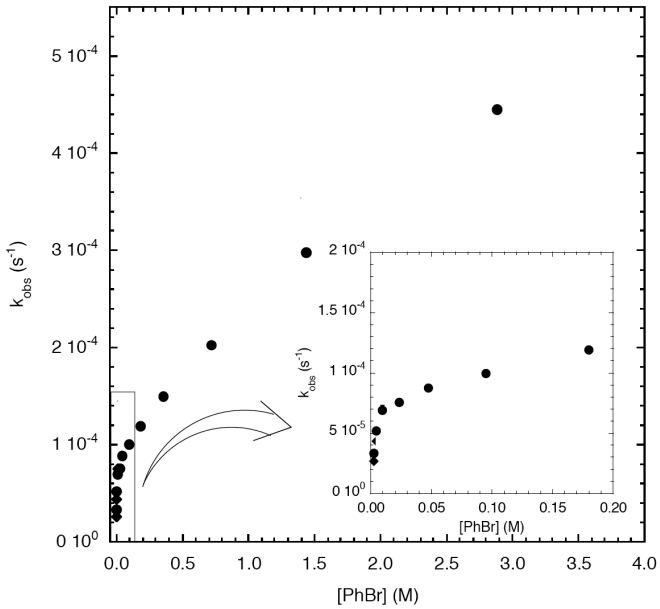

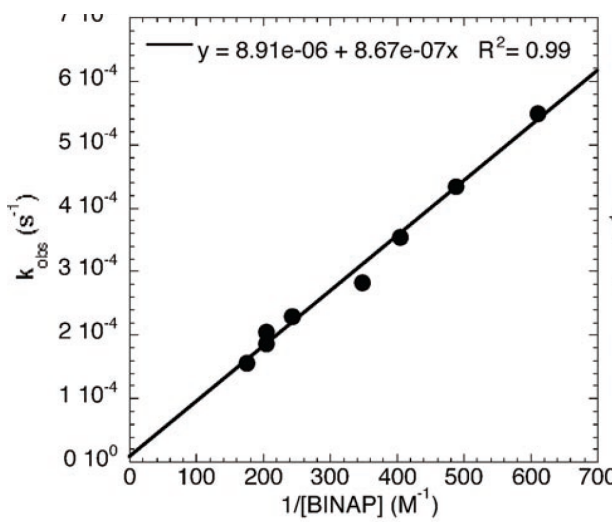

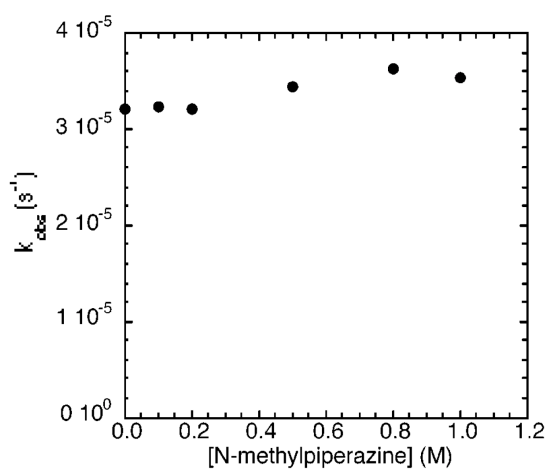

Hartwig determined the kinetic order of each of the reactants for the stoichiometric addition of $Pd(BINAP)_2$ to phenyl bromide. He reported the following data. What does the following data tell you about the reaction?

(5 – continued)
(d) Based on this data, which pathway (A or B) is the dominant pathway?

(e) Based on this data, revise your proposed rate law for the dominant pathway, if necessary, to show that the kinetic data supports the dominant mechanistic pathway you picked in part (d).

6. (25 points) The Buchwald/Blackmond vs. Hartwig debate extended far beyond the role of amine in oxidative addition. Each research team had conducted mechanistic experiments to understand the mechanism of Pd-catalyzed C–N cross-coupling reactions. Their mechanistic data conflicted, as did their proposed mechanisms. (Shekhar, S.; Ryberg, P.; Hartwig, J. F.; Mathew, J. S.; Blackmond, D. G.; Strieter, E. R.; Buchwald, S. L. *J. Am. Chem. Soc.* **2006**, *128*, 3584)

(a)

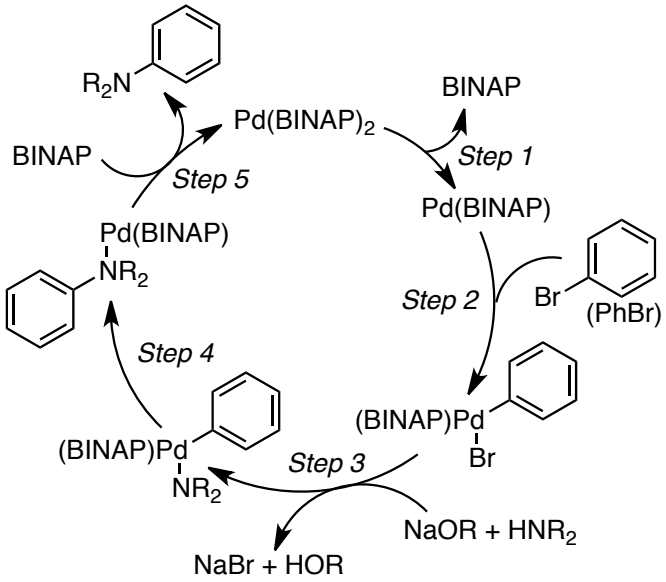

Hartwig originally proposed the following catalytic cycle. In his initial experiments, he thought that the reaction was zero order in phenyl bromide and zero order in BINAP. $Pd(BINAP)_2$ was the only Pd resting state in these reactions. Based on this data, which step of Hartwig's catalytic cycle must be the rate-limiting step?

(b) Based on the data in part (a), write a rate law for Hartwig's catalytic cycle in terms of observable species. For rate constants, please number them according to the appropriate step, i.e., k_1 and k_{-1} for Step 1.

(6 – continued)

(c)

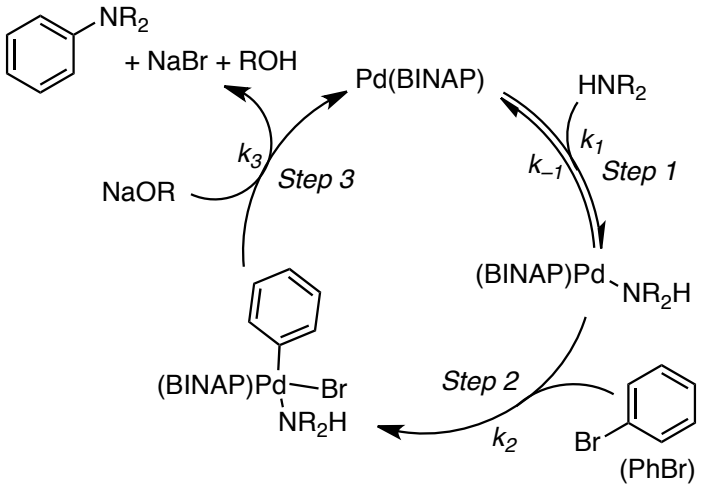

In contrast, Buchwald & Blackmond proposed a different mechanism (shown below), in which $Pd(BINAP)_2$ was not in the catalytic cycle. They based their proposal on the observation that the reaction proceeded more quickly with higher concentrations of amine. Write a rate law for this catalytic cycle in "one plus" format, assuming Step 2 is rate-limiting and subsequent steps to regenerate Pd(BINAP) are fast and irreversible. Use specific rate constants (k_1, k_2, etc.).

(6 – continued)

(d)

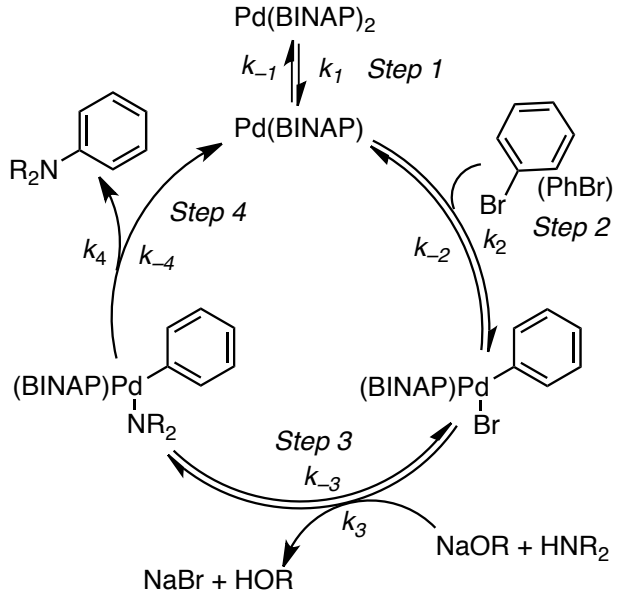

During the debate, it became clear that both research teams had made mistakes either in their experiments or in their interpretation of the data. Working together, Hartwig, Buchwald and Blackmond revised their proposed catalytic cycle as shown in the following scheme.

Write a general rate law for this catalytic cycle in "one plus" format. You may use generic observable rate constants for each of the terms in the rate law (C_1, C_2, etc.)

(6 – continued)

(e)

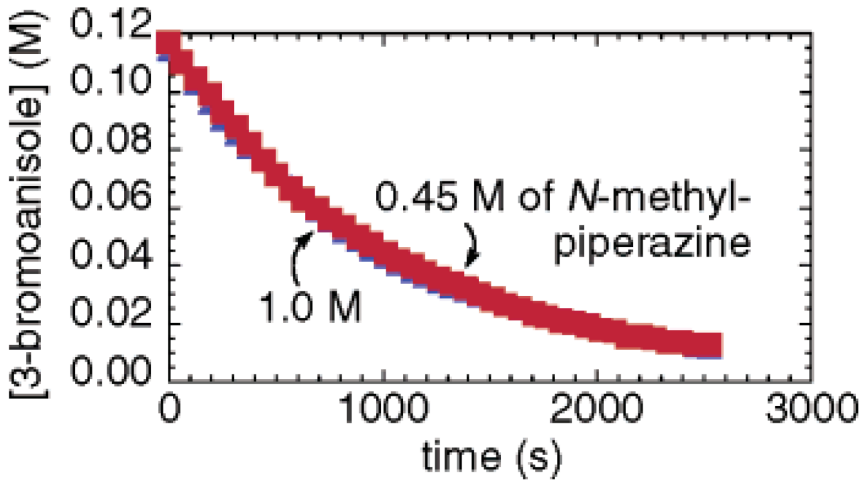

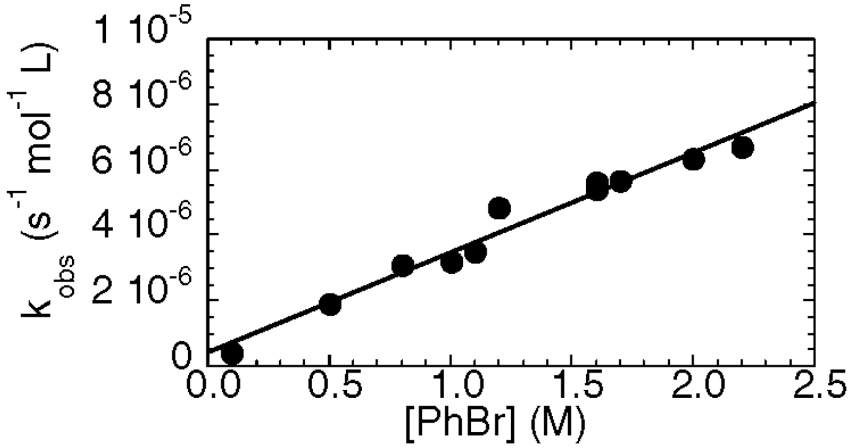

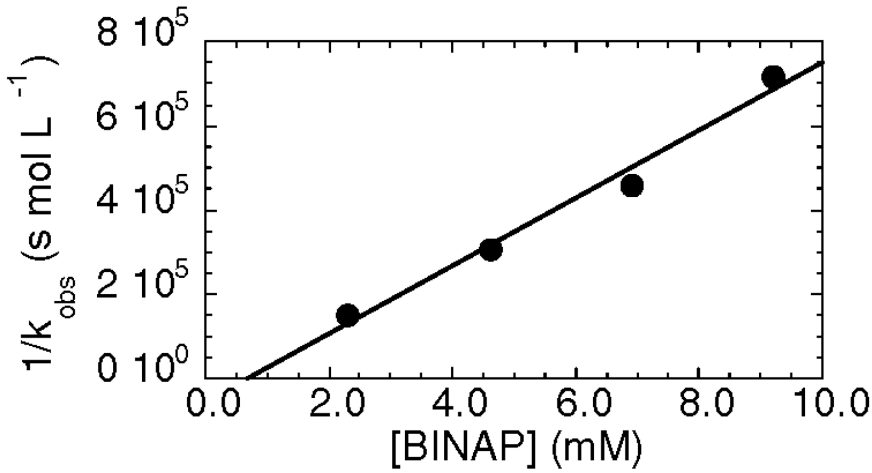

What do the following plots tell you?

(Note: For the above plot, 3-bromoanisole was used in place of PhBr and *N*-methylpiperazine was used as HNR_2.)

(6 – continued)

(f) Based on the data in part (e), which step is likely to be the rate-limiting step?

(g) By using ^{31}P NMR, the researchers were able to observe only $Pd(BINAP)_2$ throughout the course of the reaction and therefore assert that $Pd(BINAP)_2$ is the only catalyst resting state. Based on this information and the information in parts (e) and (f), please write the rate equation for this catalytic cycle in terms of $[Pd]_T$, [ArBr], $[HNR_2]$, [NaOR], and [BINAP], using the rate constants shown in the catalytic cycle in part (d).

(h) Draw a reaction coordinate diagram consistent with the proposed mechanism and rate law. Clearly label all ground states.

This page has intentionally been left blank, so that you may use it for scratch paper.

This page has intentionally been left blank, so that you may use it for scratch paper.